https://t.me/joinchat/wwc3WbVZ6MtkYWU0 www.igexams.com

OXFORD
INTERNATIONAL
AQA EXAMINATIONS

Please write clearly in block capitals.

Centre number | | | | | | Candidate number | | | | |

Surname _____

Forename(s) _____

Candidate signature _____

INTERNATIONAL GCSE
PHYSICS

Paper 2

Thursday 6 June 2019 07:00 GMT Time allowed: 1 hour 30 minutes

Materials
For this paper you must have:
- a ruler
- a scientific calculator
- the Physics Equations Sheet (enclosed).

Instructions
- Use black ink or black ball-point pen.
- Fill in the boxes at the top of this page.
- Answer **all** questions in the spaces provided.
- If you need extra space for your answer(s), use the lined pages at the end of this book. Write the question number against your answer(s).
- Do all rough work in this book. Cross through any work you do not want to be marked.
- In all calculations, show clearly how you worked out your answer.

Information
- The maximum mark for this paper is 90.
- The marks for questions are shown in brackets.
- You are expected to use a calculator where appropriate.

For Examiner's Use	
Question	Mark
1	
2	
3	
4	
5	
6	
7	
8	
TOTAL	

Do not write outside the box

Answer **all** questions in the spaces provided.

0 1

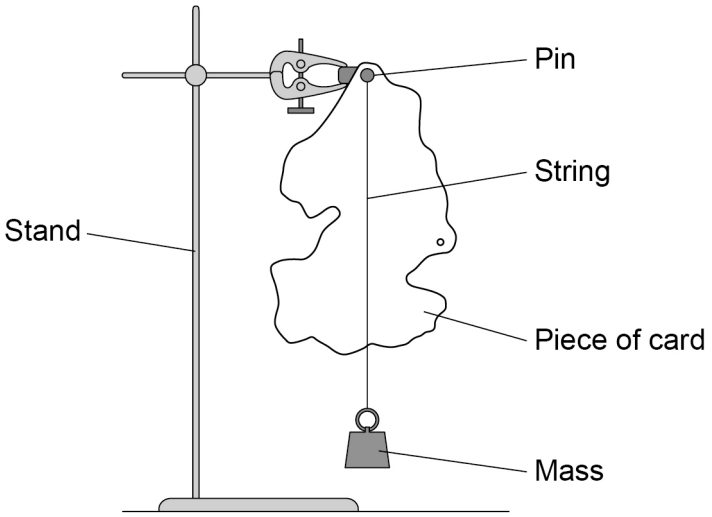

Figure 1

A student wanted to find the centre of mass of a large, thin piece of card.

Figure 1 shows the apparatus the student used.

This is the method used:

1 Attach a mass to a piece of string.
2 Hang the piece of string from a pin that passes through the card.
3 Draw a line on the piece of card to mark the position of the string.

0 1 . 1 Which statement correctly describes the centre of mass of the piece of card?

Tick (✓) **one** box.

[1 mark]

The point at which all of the mass is located. ☐

The point at which most of the mass is located. ☐

The point at which the mass is a maximum value. ☐

The point at which the mass may be thought to be concentrated. ☐

Do not write outside the box

0 1 . 2 Where is the centre of mass of the piece of card located?

Tick (✓) **one** box.

[1 mark]

Above the pin ☐

At the position of the pin ☐

Directly below the pin ☐

To the left of the pin ☐

0 1 . 3 What is the name of the force that causes the string to hang vertically?

[1 mark]

_____

0 1 . 4

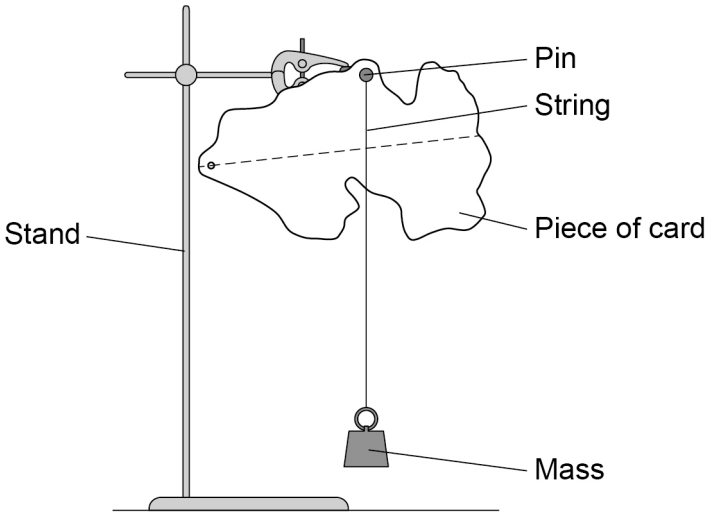

Figure 2

Then the student hung the piece of card from a different point as shown in **Figure 2**.

The student marked the new position of the string.

How can the student use the two lines drawn on the card to find the centre of mass of the card?

[1 mark]

_____

_____

Question 1 continues on the next page

Do not write outside the box

0 1 . 5 Which of the following suggestions would improve the investigation?

Tick (✓) **one** box.

[1 mark]

Find the centre of mass of the same shape made from different materials. ☐

Hang the card from another point and mark the position of the string again. ☐

Repeat the experiment with a different card shape and compare the results. ☐

Vary the mass attached and hang the card shape from the same point. ☐

0 1 . 6

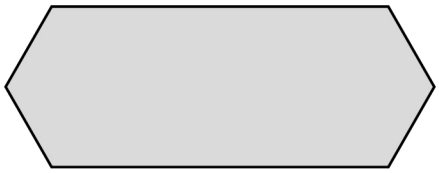

Figure 3

Figure 3 shows a different piece of thin card.

Show how you can find the position of the centre of mass of this piece of card.

Draw your answer on **Figure 3**.

[1 mark]

Do not write outside the box

0 1 . 7

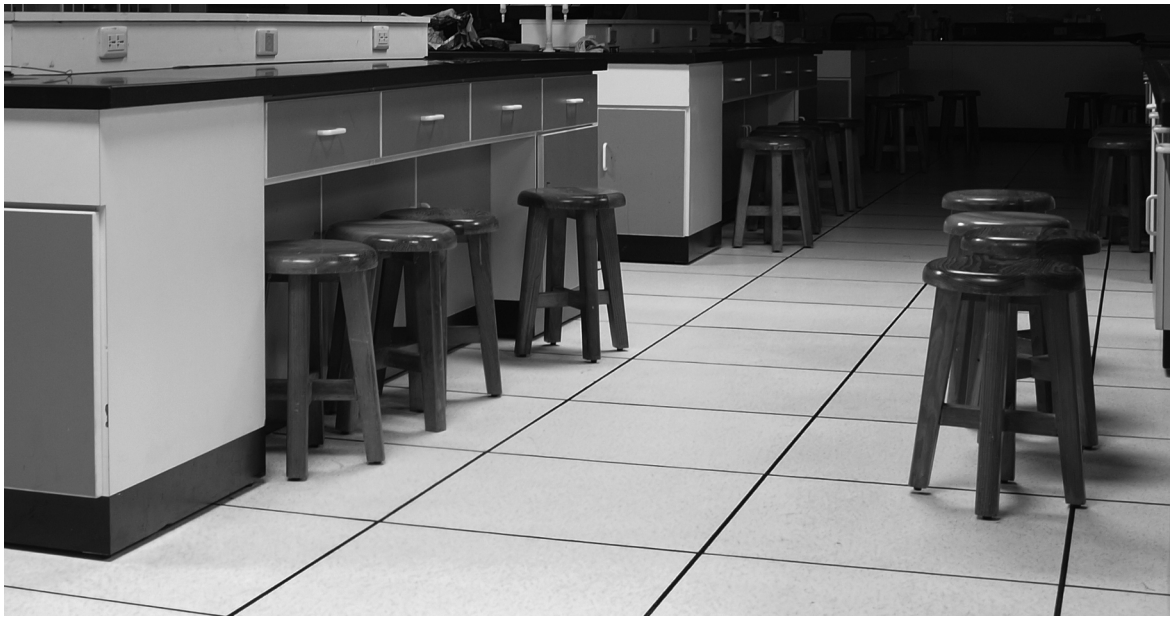

Figure 4

Figure 4 shows some stools in a school science laboratory.

Accidents can happen if a stool topples whilst a student is sat on the stool.

Give **two** ways the stool could be designed to make it less likely to topple.

[2 marks]

1 _____

_____

2 _____

_____

0 1 . 8 One stool has a mass of 5.0 kg.

Calculate the weight of the stool.

gravitational field strength = 9.8 N/kg

Use the Physics Equations Sheet.

[2 marks]

_____

_____

_____

Weight = _____ N

10

Do not write outside the box

0 2 There are more atoms of hydrogen in the human body than of any other element.

0 2 . 1

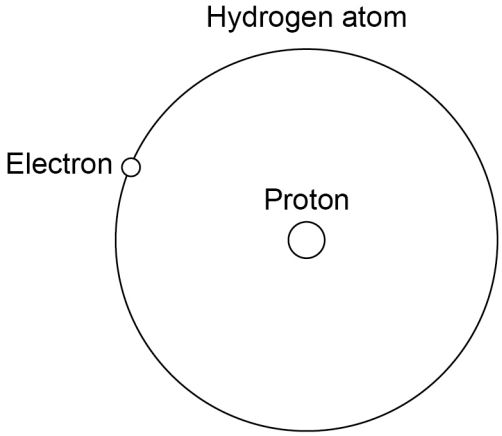

Figure 5

Figure 5 shows an atom of hydrogen.

Explain why an atom of hydrogen has no overall electric charge.

[2 marks]

_____

_____

_____

_____

0 2 . 2 Complete the sentence.

Choose the answer from the box.

[1 mark]

ions	**isotopes**	**neutral**	**radioactive**

Hydrogen atoms that lose an electron become _____ .

Do not write outside the box

0 2 . 3 Most atoms are made up of three different types of particles.

Complete **Table 1**.

[2 marks]

Table 1

Particle	Relative mass	Relative charge
proton		1
neutron	1	
electron	very small	

0 2 . 4 Most of the mass of a human body comes from two elements, carbon (C) and oxygen (O).

The elements are shown in **Figure 6**.

Figure 6

$^{12}_{6}C$ $^{16}_{8}O$

Describe the differences between the atoms of the two elements in **Figure 6**.

[4 marks]

9

Do not write outside the box

0 3 Waves can be transverse or longitudinal.

0 3 . 1 What name is given to the distance from one peak on a transverse wave to the next peak?

Tick (✓) **one** box.

[1 mark]

- Amplitude ☐
- Frequency ☐
- Period ☐
- Wavelength ☐

0 3 . 2 What is the name given to the time taken for one complete oscillation of a wave?

Tick (✓) **one** box.

[1 mark]

- Amplitude ☐
- Frequency ☐
- Period ☐
- Wavelength ☐

0 3 . 3 Complete the following sentences about waves.

[2 marks]

Longitudinal waves have oscillations that are _____

to the direction of energy transfer.

Transverse waves have oscillations that are _____

to the direction of energy transfer.

Do not write outside the box

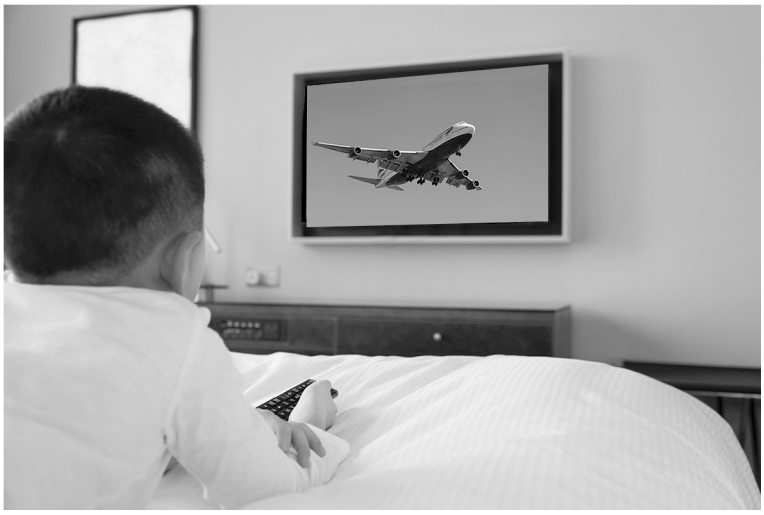

Figure 7

Figure 7 shows a boy watching television. The television emits light waves and sound waves.

0 3 . 4 The boy hears a sound wave emitted by the television. The sound wave has a frequency of 2500 Hz and a wavelength of 13.8 cm.

Calculate the speed of the sound wave through the air.

Use the Physics Equations Sheet.

[3 marks]

Speed of sound wave through the air = _____ m/s

Question 3 continues on the next page

https://t.me/joinchat/wwc3WbVZ6MtkYWU0 www.igexams.com

Do not write outside the box

0 3 . 5 The light waves emitted by the television travel faster than the sound waves.

The boy does not notice that the light waves and the sound waves travel at different speeds.

Explain why.

[2 marks]

9

Do not write outside the box

0 4 Pencils contain graphite.

When a length of graphite is used in an electric circuit, it behaves like a resistor and conducts electricity.

0 4 . 1 Complete the following sentence.

[1 mark]

Graphite conducts electricity because it contains free _____ .

A student investigated how the current in the graphite varies with the potential difference across it.

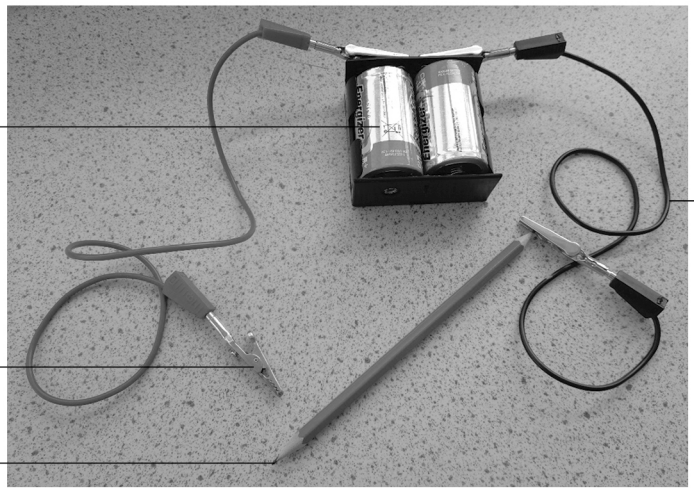

Figure 8

Figure 8 shows some of the apparatus used.

0 4 . 2 The student connected the pencil to a battery using crocodile clips and connecting leads.

List **three** other pieces of apparatus that the student should use that are not shown in **Figure 8**.

[2 marks]

1 _____

2 _____

3 _____

Question 4 continues on the next page

Do not write outside the box

0 4 . 3 The student disconnected the battery between readings.

Explain why this improves the investigation.

[2 marks]

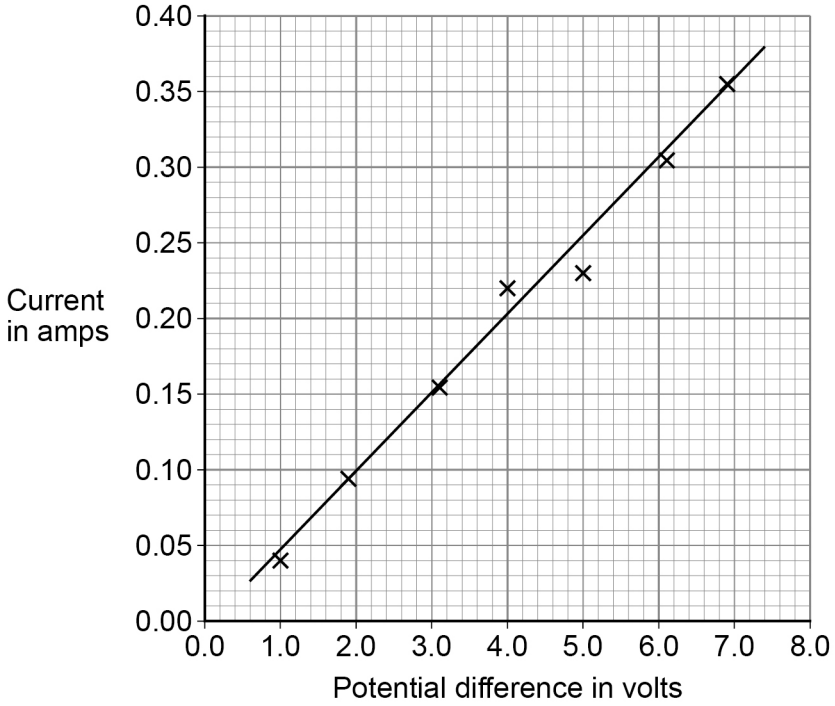

Figure 9

Figure 9 shows the results.

0 4 . 4 Give a conclusion that can be made from the graph in **Figure 9**.

Justify your answer.

[2 marks]

Do not write outside the box

0 4 . 5 Experimental data can contain random errors and systematic errors.

Explain how the data in **Figure 9** shows evidence of random errors and systematic errors.

[4 marks]

Question 4 continues on the next page

Do not write outside the box

The student did a similar investigation using different pencils that contained different lengths of graphite. The lengths of graphite all had the same diameter.

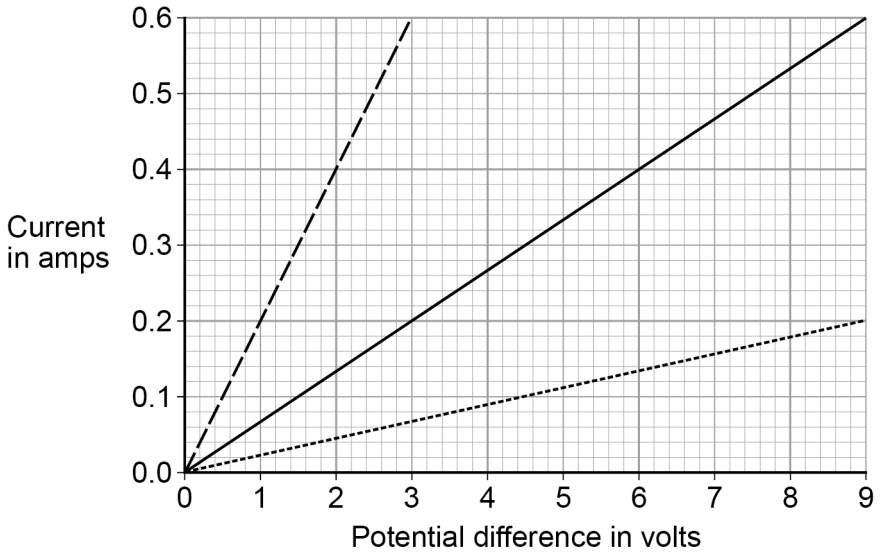

Figure 10

Figure 10 shows the results.

0 4 . 6 Calculate the resistance of the longest piece of graphite in **Figure 10**.

Use the Physics Equations Sheet.

Give the unit.

[5 marks]

Resistance = _____

Unit = _____

16

Do not write outside the box

0 5

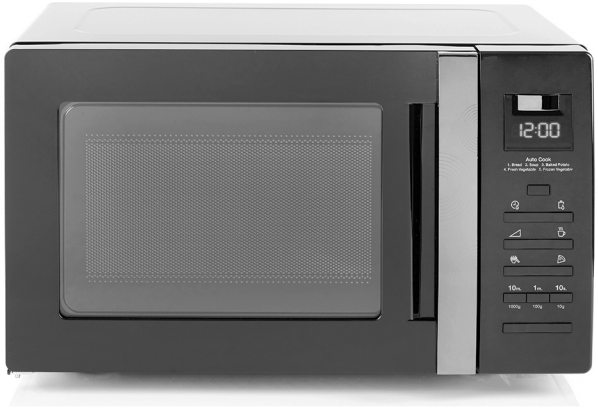

Figure 11

Figure 11 shows a microwave oven. The microwave oven is connected to the mains supply.

0 5 . 1 The mains supply is alternating current.

What is meant by alternating current?

[1 mark]

Question 5 continues on the next page

Do not write outside the box

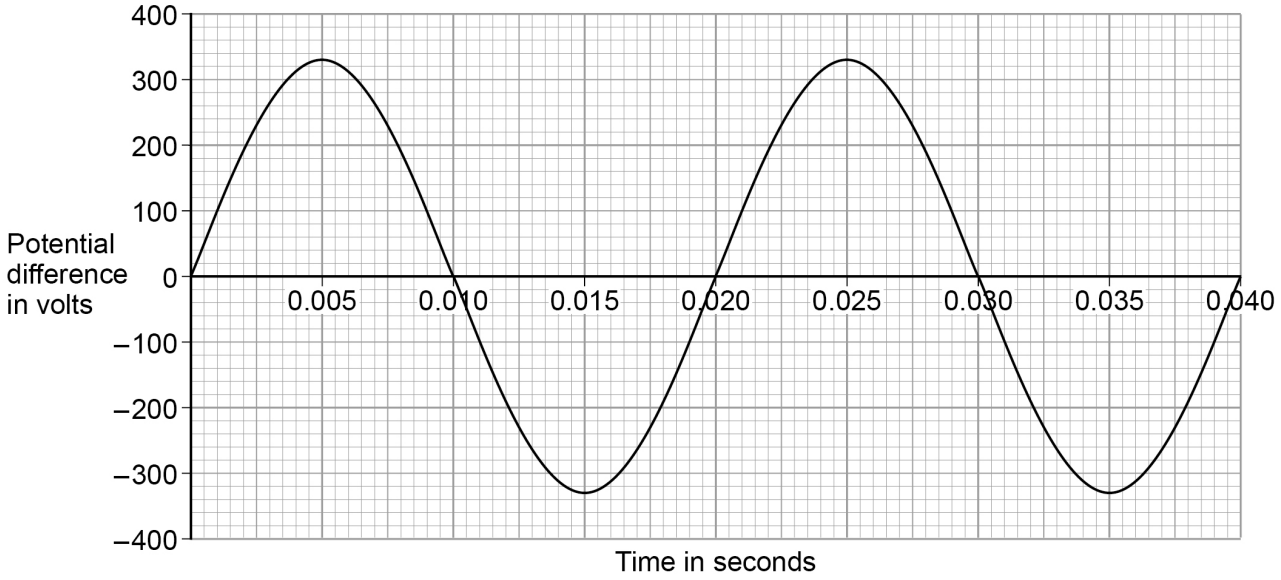

Figure 12

Figure 12 shows how the potential difference of the mains supply varies with time.

0 5 . 2 Determine the peak potential difference of the mains supply.

[1 mark]

Peak potential difference = _____ V

0 5 . 3 Determine the frequency of the mains supply.

Show your working.

[2 marks]

Frequency = _____ Hz

Do not write outside the box

0 5 . 4 **Figure 13** shows some information from the back of the microwave oven.

Figure 13

Input = 1200–1400 W
Output = 750–875 W

The efficiency of the microwave oven is constant.

Calculate the efficiency of the microwave oven.

Use the Physics Equations Sheet.

[2 marks]

Efficiency = _____

0 5 . 5 The microwave oven has a metal casing.

Explain why it is important that the microwave oven is earthed.

[2 marks]

Question 5 continues on the next page

https://t.me/joinchat/wwc3WbVZ6MtkYWU0 www.igexams.com

Do not write outside the box

0 5 . 6 Fuses and circuit breakers are safety features used in electrical systems.

Compare the use of circuit breakers and fuses in electrical systems.

[4 marks]

12

https://t.me/joinchat/wwc3WbVZ6MtkYWU0 www.igexams.com

Do not write outside the box

Turn over for the next question

DO NOT WRITE ON THIS PAGE
ANSWER IN THE SPACES PROVIDED

Do not write outside the box

0 6

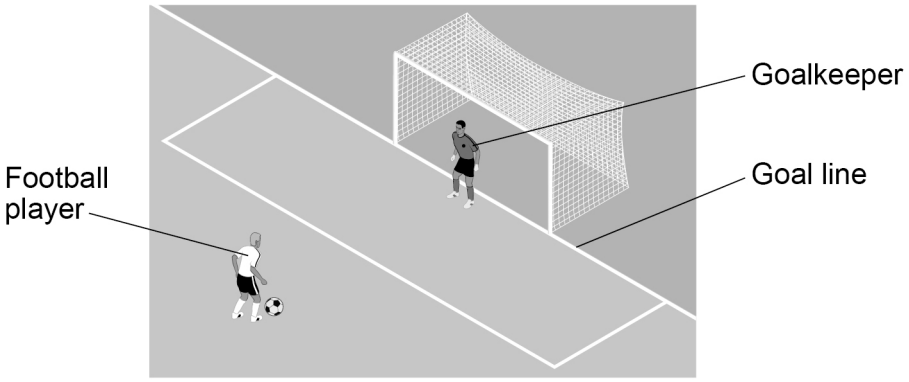

Figure 14

Figure 14 shows a football player kicking a ball towards the goal. The goalkeeper is trying to stop the ball crossing the goal line.

After being kicked the ball has a speed of 20 m/s.

0 6 . 1 The mass of the ball is 450 g.

Calculate the kinetic energy of the ball.

Use the Physics Equations Sheet.

[3 marks]

Kinetic energy = _____ J

Do not write outside the box

0 6 . 2 The distance from where the ball was kicked to the goal line is 11.4 m. It takes the goalkeeper 0.65 seconds to react and move his hand to the point where the ball will cross the line.

Determine if the goalkeeper can stop the ball with his hand before the ball crosses the line.

[4 marks]

Question 6 continues on the next page

Do not write outside the box

0 6 . 3

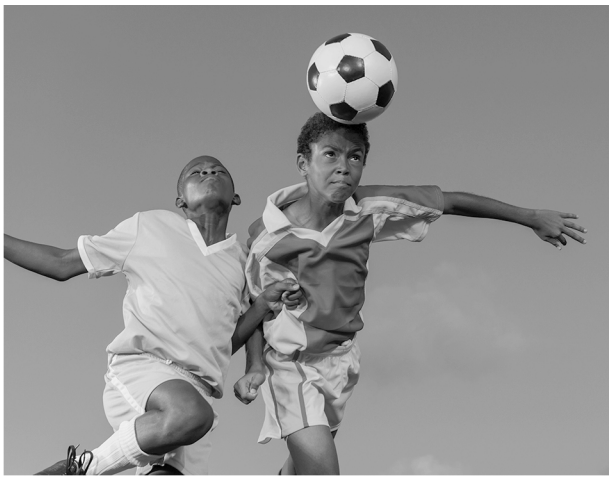

Figure 15

Figure 15 shows two boys playing football.

One of the boys heads the ball. In some countries heading the ball is banned in matches for young players.

Suggest why players may be injured when heading the ball.
Use ideas about momentum in your answer.

[3 marks]

10

https://t.me/joinchat/wwc3WbVZ6MtkYWU0 www.igexams.com

Do not write outside the box

Turn over for the next question

DO NOT WRITE ON THIS PAGE
ANSWER IN THE SPACES PROVIDED

Do not write outside the box

0 7 A student investigated how the force needed to break a wire varies with the diameter of the wire.

0 7 . 1 **Table 2** shows the results of the investigation.

Table 2

Diameter of wire in mm	Force needed to break the wire in newtons
0.14	3.7
0.16	5.0
0.18	6.3
0.20	7.9
0.22	9.8
0.24	11.9
0.26	14.5

Plan an investigation that would safely produce the results in **Table 2**.

You may include a diagram in your answer.

[4 marks]

Do not write outside the box

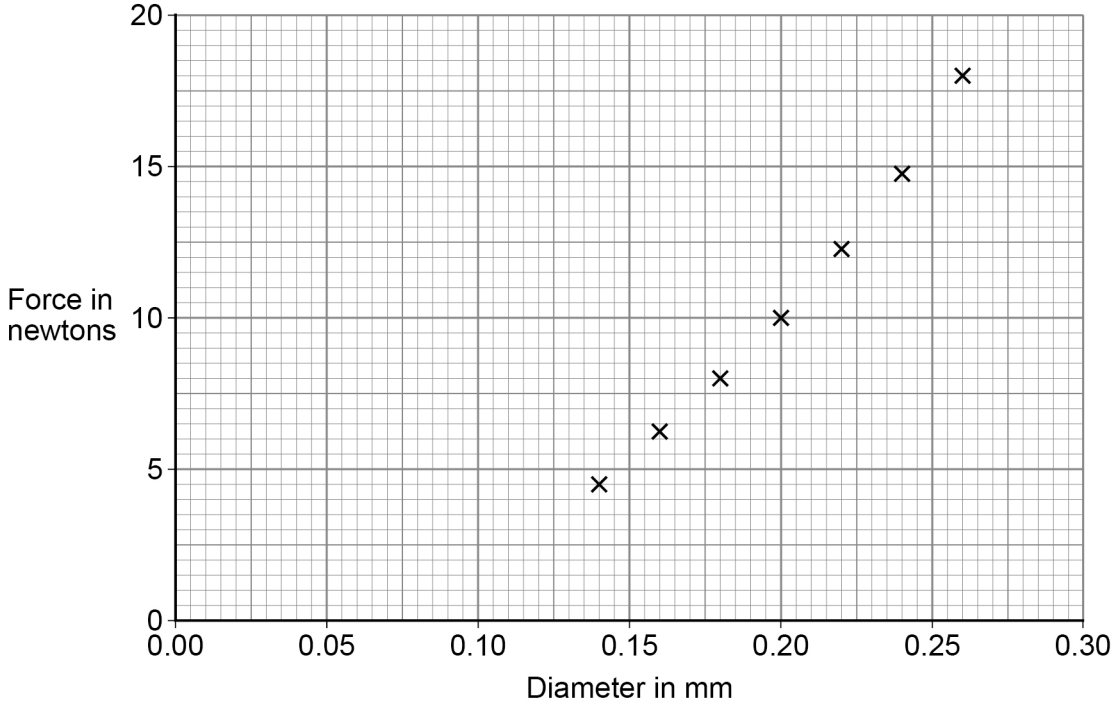

Figure 16

Figure 16 is a graph of the results.

0 7 . 2 Determine the force required to break a wire with a diameter of 0.10 mm.

[2 marks]

_____

_____

Breaking force = _____ N

Question 7 continues on the next page

Do not write outside the box

0 7 . 3 When a force is first applied to a piece of wire, the wire behaves like a spring and stores 2.25×10^{-3} J of elastic potential energy.

Calculate the extension of the wire.

Give your answer in mm.

spring constant = 2000 N/m

Use the Physics Equations Sheet.

[4 marks]

Extension = _____ mm

10

Do not write outside the box

0 8

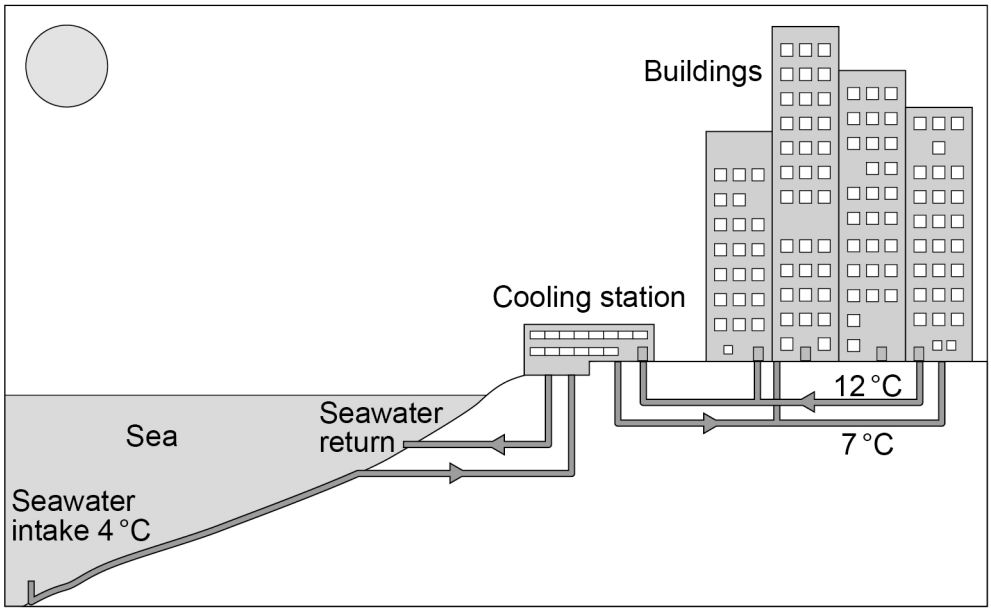

Figure 17

Figure 17 shows a system that uses cold sea water to cool buildings.

0 8 . 1 Some of the energy from the Sun is absorbed by the surface of the sea.

Explain why heating the water at the surface increases the rate of evaporation from the sea.

[3 marks]

Question 8 continues on the next page

Do not write outside the box

0 8 . 2 Energy from the Sun that is absorbed by the sea does not heat up the water deep below the surface.

Explain why.

[4 marks]

0 8 . 3 The cooling station shown in **Figure 17** has a power of 315 MW. It cools water from 12 °C to 7 °C.

Calculate the mass of water that the cooling station can cool each second.

specific heat capacity of water = 4200 J/kg °C

Use the Physics Equations Sheet.

[4 marks]

Mass of water each second = _____ kg

Do not write outside the box

0 8 . 4

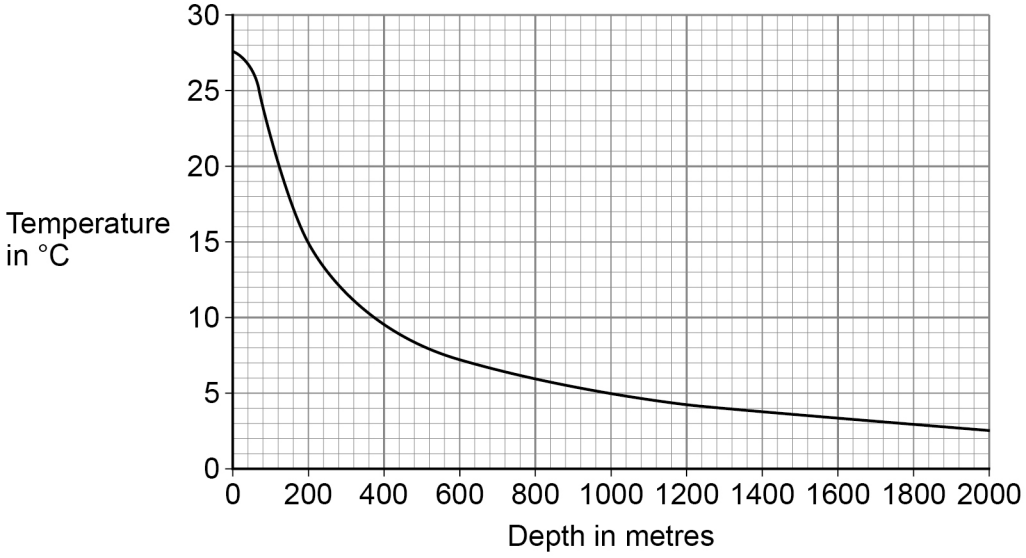

Figure 18

Figure 18 shows the temperature of the sea at different depths.

Explain why sea water is not pumped up to the cooling station from depths greater than 1700 m.

[3 marks]

14

END OF QUESTIONS

https://t.me/joinchat/wwc3WbVZ6MtkYWU0 www.igexams.com

Do not write outside the box

There are no questions printed on this page

DO NOT WRITE ON THIS PAGE
ANSWER IN THE SPACES PROVIDED

https://t.me/joinchat/wwc3WbVZ6MtkYWU0 www.igexams.com

Do not write outside the box

Question number	Additional page, if required. Write the question numbers in the left-hand margin.

https://t.me/joinchat/wwc3WbVZ6MtkYWU0 www.igexams.com

Do not write outside the box

Question number	**Additional page, if required.** **Write the question numbers in the left-hand margin.**

https://t.me/joinchat/wwc3WbVZ6MtkYWU0 www.igexams.com

Do not write outside the box

Question number	Additional page, if required. Write the question numbers in the left-hand margin.

https://t.me/joinchat/wwc3WbVZ6MtkYWU0 www.igexams.com

Do not write outside the box

Question number	**Additional page, if required.** **Write the question numbers in the left-hand margin.**

https://t.me/joinchat/wwc3WbVZ6MtkYWU0 www.igexams.com

Do not write outside the box

Question number	Additional page, if required. Write the question numbers in the left-hand margin.

https://t.me/joinchat/wwc3WbVZ6MtkYWU0 www.igexams.com

Do not write outside the box

There are no questions printed on this page

DO NOT WRITE ON THIS PAGE
ANSWER IN THE SPACES PROVIDED

Copyright information

For confidentiality purposes, acknowledgements of third-party copyright material are published in a separate booklet rather than including them on the examination paper or support materials. This booklet is published after each examination series and is available for free download from www.oxfordaqaexams.org.uk after the live examination series.

Permission to reproduce all copyright material has been applied for. In some cases, efforts to contact copyright-holders may have been unsuccessful and Oxford International AQA Examinations will be happy to rectify any omissions of acknowledgements. If you have any queries please contact the Copyright Team, AQA, Stag Hill House, Guildford, GU2 7XJ.

Copyright © 2019 Oxford International AQA Examinations and its licensors. All rights reserved.