www.igcexams.com

Cambridge Assessment International Education

Cambridge IGCSE™

BIOLOGY **0610/22**

Paper 2 Multiple Choice (Extended) **February/March 2021**

45 minutes

You must answer on the multiple choice answer sheet.

You will need: Multiple choice answer sheet
Soft clean eraser
Soft pencil (type B or HB is recommended)

INSTRUCTIONS

- There are **forty** questions on this paper. Answer **all** questions.
- For each question there are four possible answers **A**, **B**, **C** and **D**. Choose the **one** you consider correct and record your choice in soft pencil on the multiple choice answer sheet.
- Follow the instructions on the multiple choice answer sheet.
- Write in soft pencil.
- Write your name, centre number and candidate number on the multiple choice answer sheet in the spaces provided unless this has been done for you.
- Do **not** use correction fluid.
- Do **not** write on any bar codes.
- You may use a calculator.

INFORMATION

- The total mark for this paper is 40.
- Each correct answer will score one mark.
- Any rough working should be done on this question paper.

This document has **16** pages. Any blank pages are indicated.

IB21 03_0610_22/4RP
© UCLES 2021

www.igexams.com

1

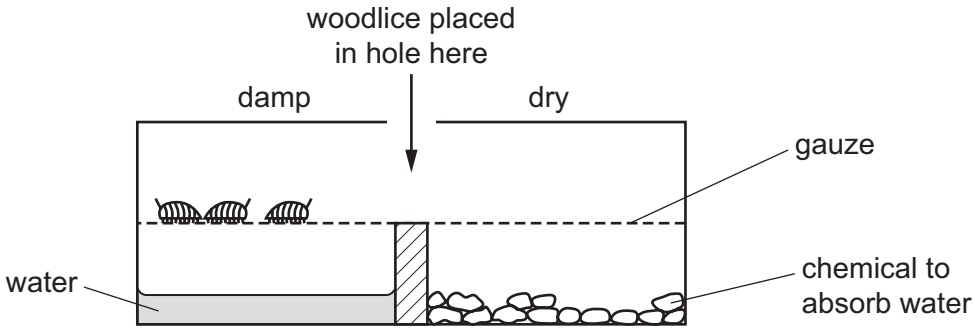

Woodlice are small organisms that live in damp places.

In an experiment, three live woodlice are put into a glass container. The diagram shows what happens after 30 minutes.

Which characteristic of living organisms is shown by this experiment?

A growth

B nutrition

C respiration

D sensitivity

2 Which species can breed with *Prunella vulgaris* to produce fertile offspring?

	Prunella modularis	*Vespula vulgaris*
A	✓	✓
B	✓	✗
C	✗	✓
D	✗	✗

key
✓ = yes
✗ = no

3 What is the correct order of arthropod groups, from those with the **most** legs to those with the fewest legs?

A arachnids → crustaceans → insects → myriapods

B arachnids → insects → myriapods → crustaceans

C myriapods → crustaceans → arachnids → insects

D myriapods → insects → arachnids → crustaceans

www.igexams.com

4

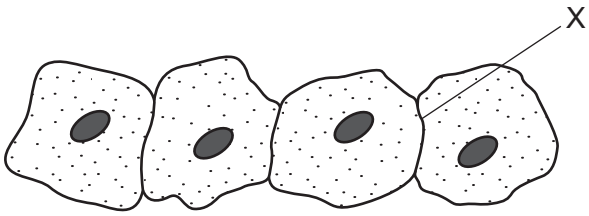

The diagram shows four animal cells, as seen under a light microscope.

What will be present at X?

A one cell membrane

B one cell wall

C two cell membranes

D two cell walls

5

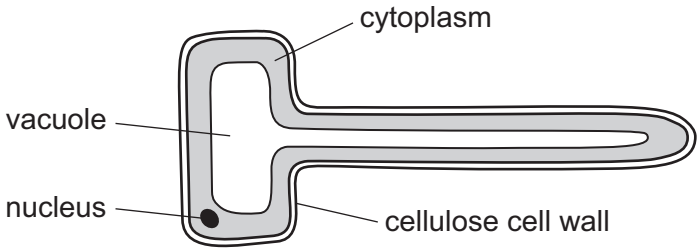

The diagram shows a root hair cell.

How is this cell modified for the absorption of water?

A It has a cellulose cell wall.

B It has a thin layer of cytoplasm.

C It has a large surface area.

D It has a large vacuole.

6

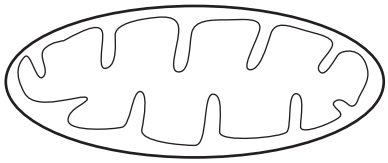

A student draws a diagram of a mitochondrion.

The diagram has a magnification of ×20 000.

The diagram is 5 cm long.

What is the actual size of the mitochondrion?

A 0.00025 μm **B** 0.0025 μm **C** 0.025 μm **D** 2.5 μm

www.igexams.com

7

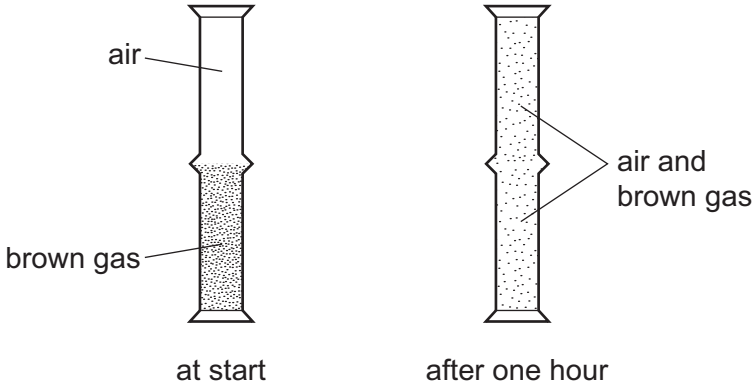

A jar of air was placed upside down on top of a jar containing a brown gas as shown.

Which process has taken place?

A diffusion both upwards and downwards

B diffusion downwards only

C diffusion upwards only

D diffusion and osmosis

8 Which row describes active transport?

	particles move through a cell membrane		energy from respiration needed
	from a region of	to a region of	
A	higher concentration	lower concentration	no
B	higher concentration	lower concentration	yes
C	lower concentration	higher concentration	no
D	lower concentration	higher concentration	yes

9 The bases on one strand of a DNA molecule have the sequence CAGCT.

What is the sequence of bases on the other strand?

A CAGCT **B** GTCGA **C** TGATC **D** GCTAG

10

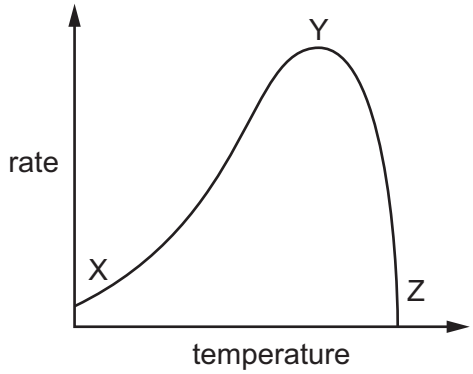

The graph shows the effect of temperature on the rate of an enzyme-controlled reaction.

Which statements are correct?

1 The collision frequency between substrate and enzyme increases between X and Y.

2 The shape of the active site is altered between Y and Z.

3 The enzyme is denatured irreversibly at X and Z.

A 1, 2 and 3 **B** 1 and 2 only **C** 1 only **D** 2 and 3 only

11

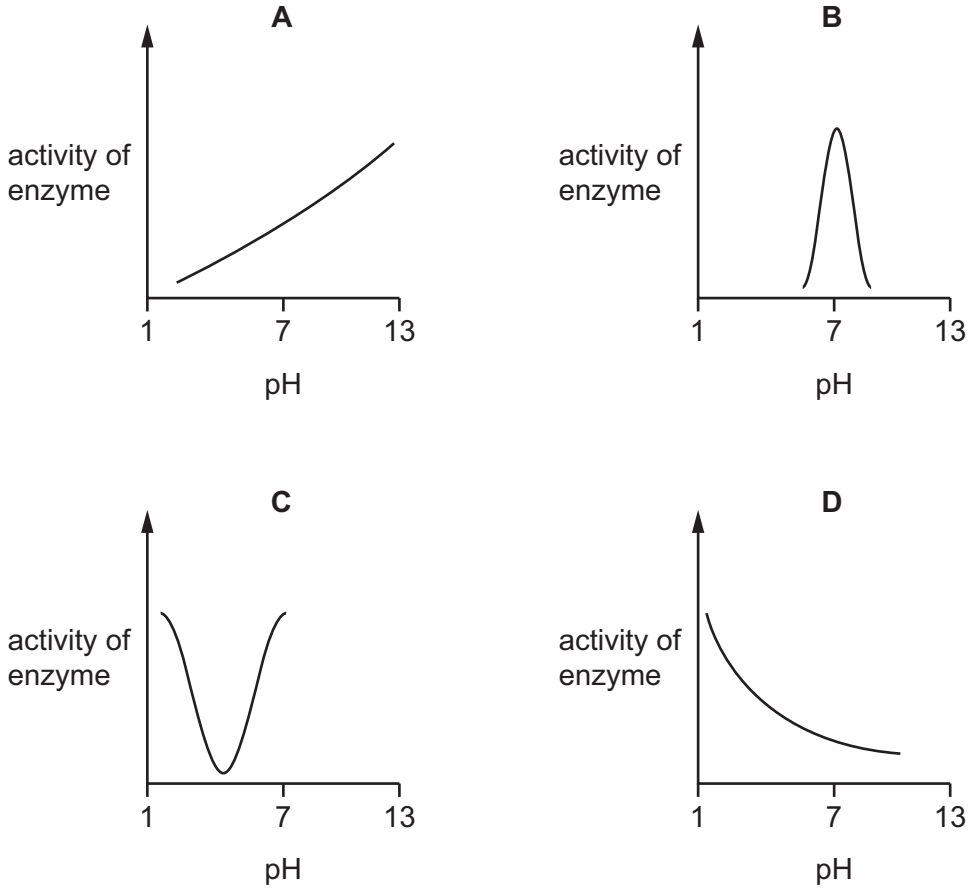

Which graph represents the effect of pH on the activity of a digestive enzyme?

12 In which process is oxygen a waste product?

A active transport

B aerobic respiration

C anaerobic respiration

D photosynthesis

13

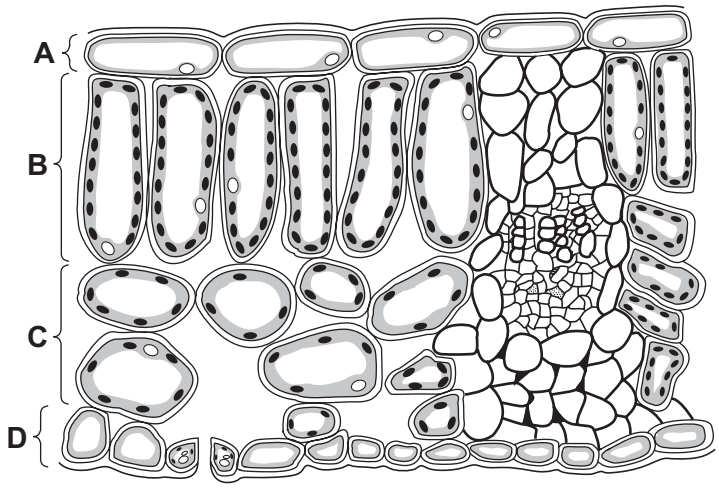

Which layer in the leaf contains interconnecting air spaces?

14

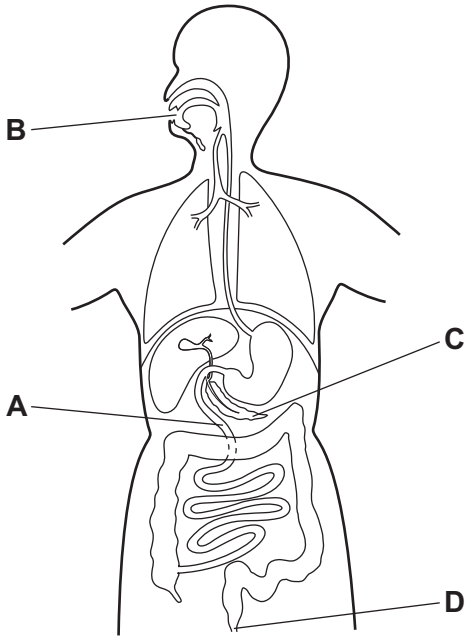

Where does egestion take place?

15

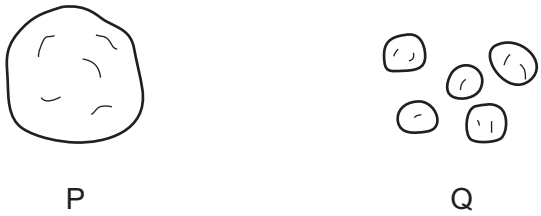

The diagram shows a fat globule (P) in one part of the alimentary canal and the same fat globule (Q) as it appears in another part of the alimentary canal.

In which parts of the alimentary canal are P and Q found?

	P	Q
A	duodenum	stomach
B	ileum	oesophagus
C	oesophagus	ileum
D	rectum	ileum

16

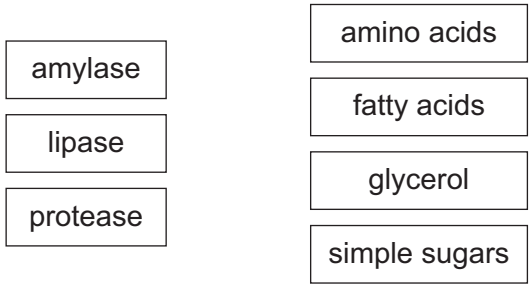

The diagram shows enzymes and the products of the reactions they catalyse.

Which diagram matches the enzymes with the correct products?

A

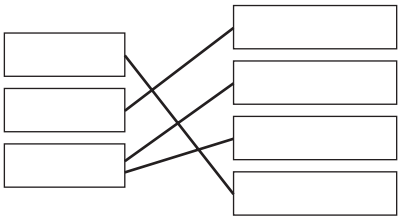

B

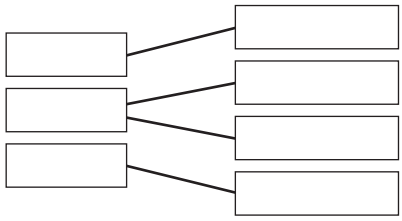

C

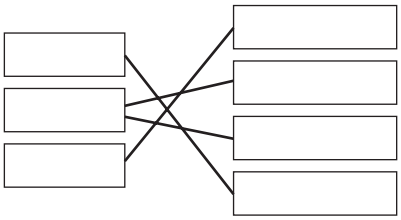

D

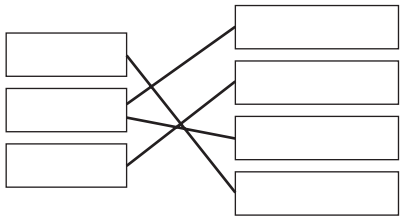

www.igexams.com

17 Which statement about a function of xylem tissue is correct?

A It carries glucose from the roots to the leaves.

B It helps to support stems and leaves.

C It is the only transport tissue in the plant.

D It carries water away from the leaves.

18 What is part of the definition of transpiration?

A the loss of water vapour from plant leaves by evaporation of water at the surfaces of the mesophyll cells

B the movement of molecules into the cells of the organism where they are used

C the movement of particles through a cell membrane from a region of lower concentration to a region of higher concentration

D the transport of mineral ions from the roots into the stem and leaves

19

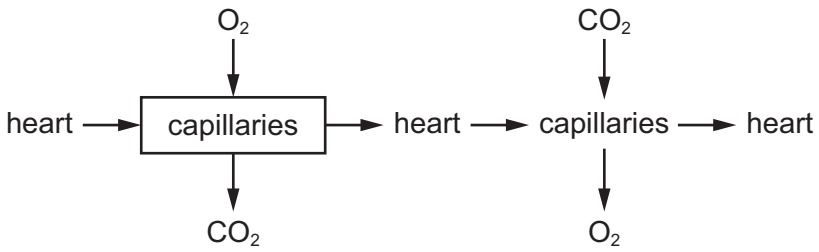

The diagram shows the circulation of blood in an organism.

In which part of the organism is the location of the capillaries in the box?

A fish body

B fish gills

C mammalian lungs

D mammalian body

20

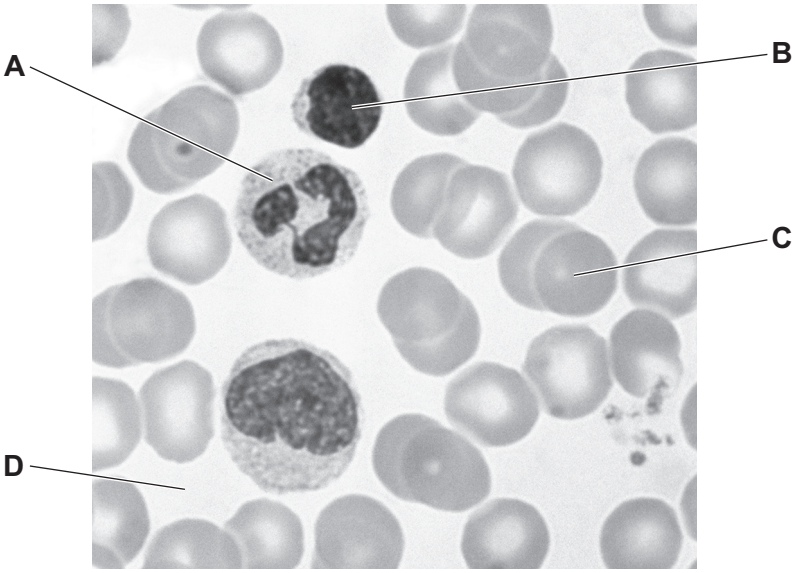

The photomicrograph shows human blood.

Which blood component can carry out the process of phagocytosis?

21 Which diagram shows how a vaccination can lead to long-term immunity?

A

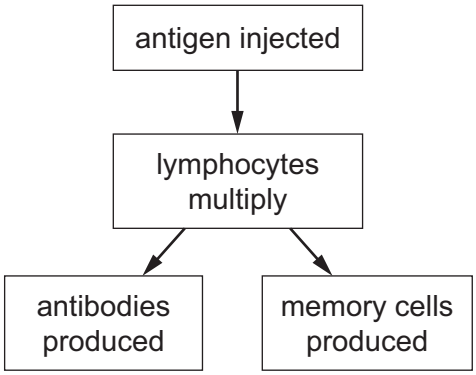

B

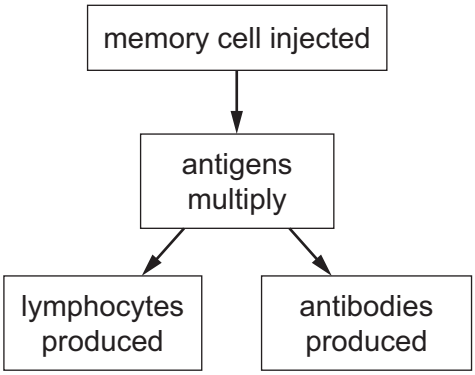

C

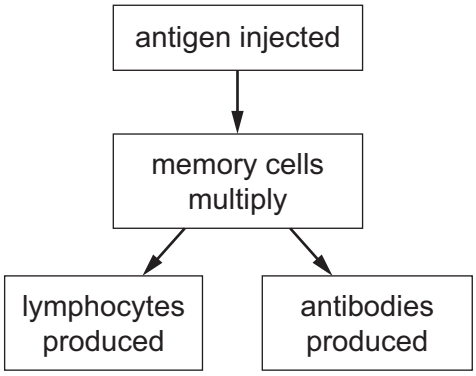

D

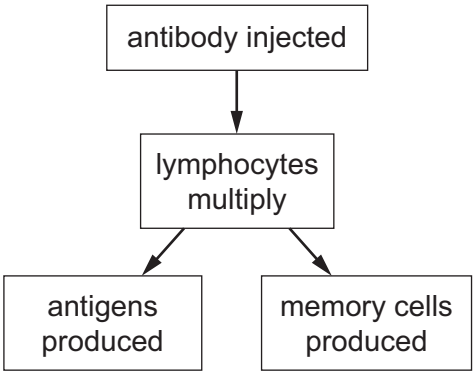

www.igexams.com

22 Air entering human lungs contains approximately 21% oxygen and 0.04% carbon dioxide.

Which row shows the concentrations of these gases in air leaving the lungs?

	percentage of oxygen in expired air	percentage of carbon dioxide in expired air
A	4	21.0
B	12	4.0
C	16	4.0
D	20	0.4

23 After running a fast race a student had pains in their leg muscles.

The pain was caused by the build-up of a product of anaerobic respiration.

Which product caused the pain?

A carbon dioxide

B ethanol

C lactic acid

D water

www.igexams.com

24

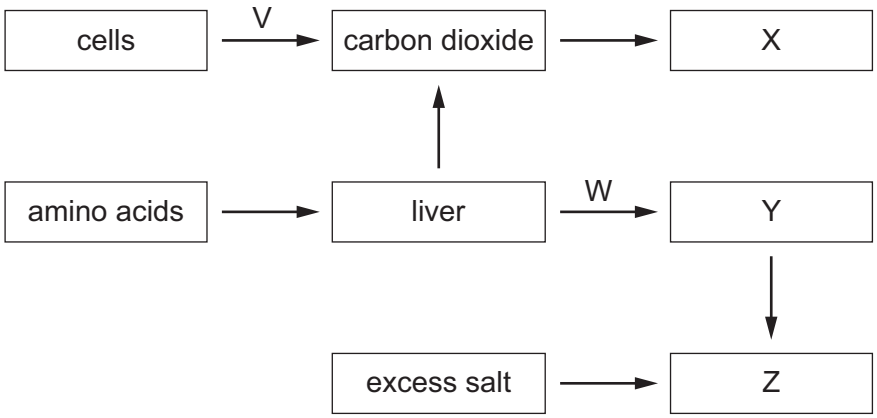

The diagram shows the production and excretion of materials from the human body.

What are V, W, X, Y and Z in the diagram?

	V	W	X	Y	Z
A	anaerobic respiration	deamination	kidneys	urea	lungs
B	anaerobic respiration	filtration	lungs	kidneys	urea
C	aerobic respiration	deamination	lungs	urea	kidneys
D	aerobic respiration	filtration	urea	lungs	kidneys

25 What is a function of a synapse?

A to allow impulses to travel in both directions

B to ensure impulses travel in one direction

C to release vesicles into the synaptic gap

D to transport neurotransmitters by osmosis

26 Hormones and the nervous system both control our bodies.

Which statement about the control provided by our hormones is correct?

A fast response and long lasting

B fast response and short lived

C slow response and long lasting

D slow response and short lived

www.igexams.com

27 Auxin is a chemical produced by plants. It controls plant growth.

Which statement about auxin is correct?

A Auxin affects the cells only where it is made.

B Auxin is equally distributed in response to light from one direction.

C Auxin elongates the cells in the shoot tip.

D Auxin is made in the shoot tip.

28 How do some antibiotics kill bacteria?

A They damage the cell wall.

B They damage the endoplasmic reticulum.

C They damage the nucleus.

D They damage the protein coat.

29 Some statements about asexual reproduction are listed.

1 Offspring are genetically identical.

2 Offspring are genetically different.

3 Only one parent is required.

4 Two parents are required.

Which statements are correct?

A 1 and 3 **B** 1 and 4 **C** 2 and 3 **D** 2 and 4

30 Which types of contact between humans can spread HIV?

1 blood transfusions

2 sexual intercourse

3 saliva

A 1 and 2 only **B** 1 and 3 only **C** 2 and 3 only **D** 1, 2 and 3

31 Which method of birth control works by preventing an egg from being released?

A condom

B contraceptive pill

C monitoring body temperature

D vasectomy

© UCLES 2021

32 What is defined as 'a thread-like structure of DNA, carrying genetic information in the form of genes'?

A allele

B chromosome

C protein

D zygote

33 The statements describe steps in protein synthesis.

1 Copies of the gene are carried to the cytoplasm as mRNA molecules.

2 Each ribosome assembles amino acids into a protein molecule.

3 The gene coding for a protein is copied in the nucleus.

4 The mRNA molecules pass through ribosomes.

Which sequence of steps is correct?

A $1 \rightarrow 2 \rightarrow 4 \rightarrow 3$

B $1 \rightarrow 3 \rightarrow 2 \rightarrow 4$

C $3 \rightarrow 1 \rightarrow 4 \rightarrow 2$

D $3 \rightarrow 4 \rightarrow 2 \rightarrow 1$

34 A sunflower has 17 chromosomes in each pollen nucleus. These nuclei are produced by the process of ……1…… in the anthers. They are genetically ……2…… all the pollen nuclei produced by those anthers. After fertilisation the resulting zygote will have ……3…… chromosomes.

Which row correctly completes gaps 1, 2 and 3?

	1	2	3
A	meiosis	identical to	34
B	meiosis	different from	34
C	mitosis	identical to	17
D	mitosis	different from	34

35 A man heterozygous for the sickle cell anaemia allele, $Hb^{S}Hb^{A}$, has children with a woman who is homozygous for the normal haemoglobin allele, $Hb^{A}Hb^{A}$.

What is the probability that the first child will be resistant to malaria?

A 0.125 **B** 0.25 **C** 0.5 **D** 0.75

36 Which leaf feature is an adaptation of xerophytes to their environment?

A hairs surrounding stomata

B large internal hollow spaces

C large numbers of stomata

D thin cuticle on both surfaces

37

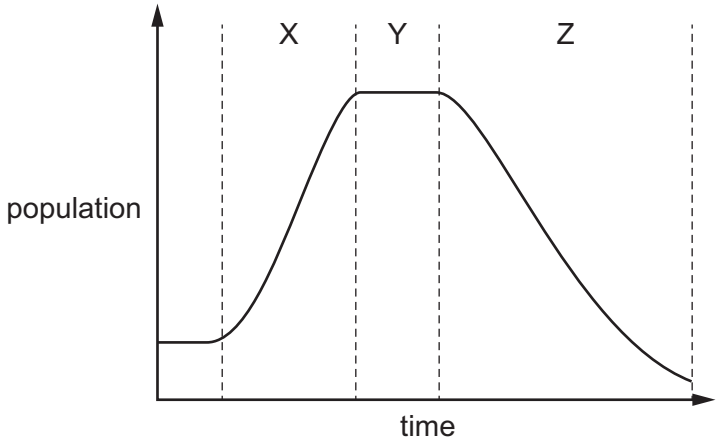

The graph shows the change in population of an organism over time in an ecosystem.

Which row correctly identifies each phase of the population graph?

	X	Y	Z
A	lag	exponential (log)	stationary
B	lag	stationary	death
C	exponential (log)	death	stationary
D	exponential (log)	stationary	death

www.igexams.com

38

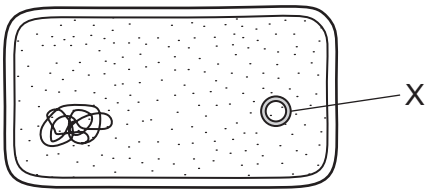

The diagram shows the structure of a bacterium.

The presence of structure X is one reason why bacteria are used in genetic engineering.

What is structure X?

A chloroplast

B mitochondrion

C nucleus

D plasmid

39 When nitrates enter a lake they cause rapid growth of algae on the surface of the water. This causes the following changes in the lake:

1 The concentration of dissolved oxygen in the water decreases.

2 Fish and other aquatic animals die.

3 Aerobic respiration in decomposers increases.

4 Producers die and decomposition increases.

In which order do these changes occur?

A $1 \rightarrow 2 \rightarrow 4 \rightarrow 3$

B $3 \rightarrow 1 \rightarrow 2 \rightarrow 4$

C $4 \rightarrow 2 \rightarrow 3 \rightarrow 1$

D $4 \rightarrow 3 \rightarrow 1 \rightarrow 2$

40 The action of which type of bacteria would cause soil to be lacking in nitrates?

A aerobic

B denitrifying

C nitrifying

D nitrogen fixing

© UCLES 2021

www.igexams.com

BLANK PAGE

Permission to reproduce items where third-party owned material protected by copyright is included has been sought and cleared where possible. Every reasonable effort has been made by the publisher (UCLES) to trace copyright holders, but if any items requiring clearance have unwittingly been included, the publisher will be pleased to make amends at the earliest possible opportunity.

To avoid the issue of disclosure of answer-related information to candidates, all copyright acknowledgements are reproduced online in the Cambridge Assessment International Education Copyright Acknowledgements Booklet. This is produced for each series of examinations and is freely available to download at www.cambridgeinternational.org after the live examination series.

Cambridge Assessment International Education is part of the Cambridge Assessment Group. Cambridge Assessment is the brand name of the University of Cambridge Local Examinations Syndicate (UCLES), which itself is a department of the University of Cambridge.

© UCLES 2021