www.igexams.com

Centre Number	Candidate Number	Name

UNIVERSITY OF CAMBRIDGE INTERNATIONAL EXAMINATIONS
International General Certificate of Secondary Education

GEOGRAPHY **0460/04**

Paper 4 Alternative to Coursework

May/June 2004

1 hour 45 minutes

INSERT

READ THESE INSTRUCTIONS FIRST

This insert contains all the Figures and Tables referred to in the Questions.

Write your Centre number, candidate number and name in the spaces provided and attach it to your answer paper/answer booklet.

This document consists of **5** printed pages and **3** blank pages.

SPA (DR) S59893/2
© UCLES 2004

UNIVERSITY of CAMBRIDGE
International Examinations

[Turn over

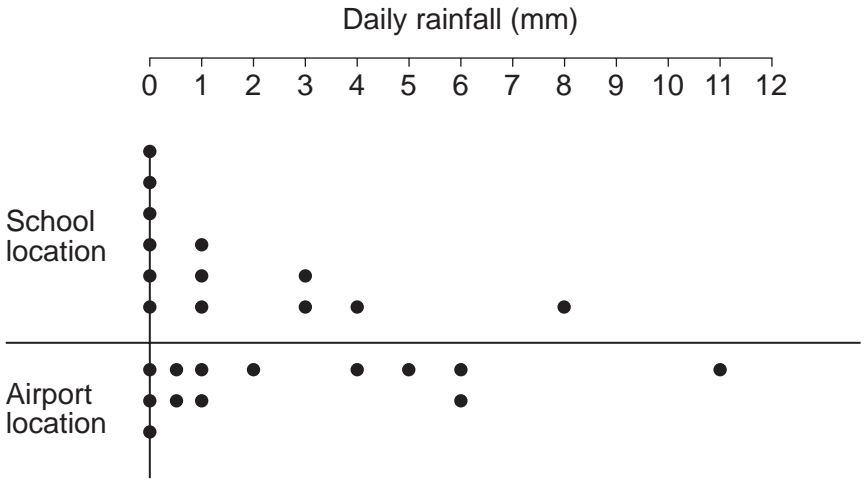

Fig. 2 for Question 1

	Results at school location		Results at airport location	
Day	Rainfall (mm)	Wind direction	Rainfall (mm)	Wind direction
1	1	N	1	N
2	0	N	0.5	N
3	0	E	0	NE
4	1	NE	2	NE
5	0	N	0.5	NE
6	0	–	0	–
7	8	S	11	S
8	9	SW	12	S
9	0	NE	1	NE
10	0	–	0	–
11	3	W	5	SW
12	1	S	4	S
13	3	SW	6	SW
14	4	SW	6	SW
Total	30		49	
Average daily rainfall	2.14 mm			

Table 1 for Question 1

© UCLES 2004

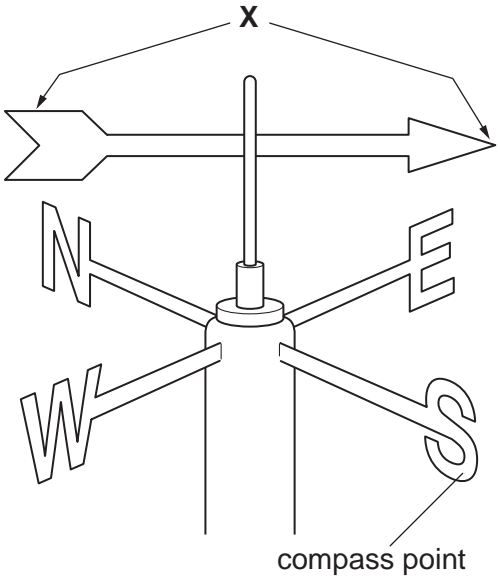

Fig. 3 for Question 1

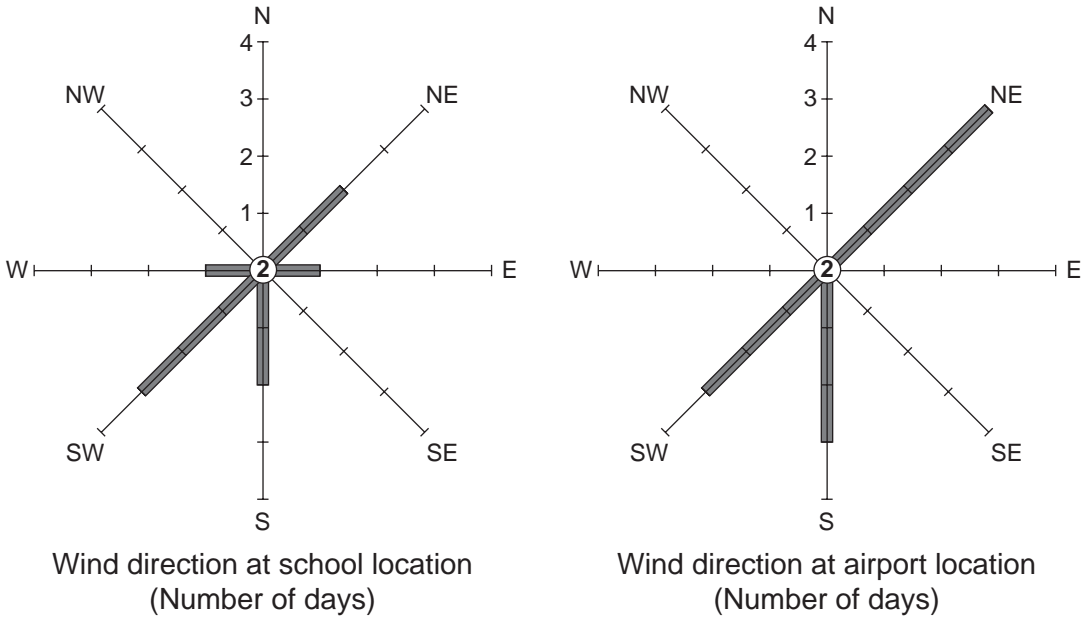

Fig. 4 for Question 1

Visitor Questionnaire

Name of student:	Date:
Time:	Weather:

Q1 How long has it taken you to travel to the park today?

Less than 30 mins. ☐ 30 – 60 mins. ☐ 1 – 2 hours ☐ 2 hours + ☐

Q2 How long are you going to stay at the park today?

0 – 3 hours ☐ 3 – 6 hours ☐ Over 6 hours ☐

Q3 What is your opinion of the facilities provided for the visitors?
Please score the following facilities out of 3
(3 = good, 2 = satisfactory, 1 = poor)

Toilets	
Litter bins	
Signposts to facilities	
Footpath signs	
Information about the area	

Q4

Thank you for your co-operation

Fig. 5 for Question 2

© UCLES 2004

The results of 100 visitors questioned

Q2. How long are you going to stay at the park today?	
	Number of visitors
0 – 3 hours	25
3 – 6 hours	60
over 6 hours	15

Table 2

Q3. Opinions of park facilities			
	3 good	2 satisfactory	1 poor
Toilets	53	40	7
Litter bins	42	56	2
Signposts to facilites	18	52	30
Footpath signs	12	49	39
Information about the area	20	33	47
Average of scores in each catergory 3, 2 or 1	29	46	25

Table 3

Both Tables for Question 2

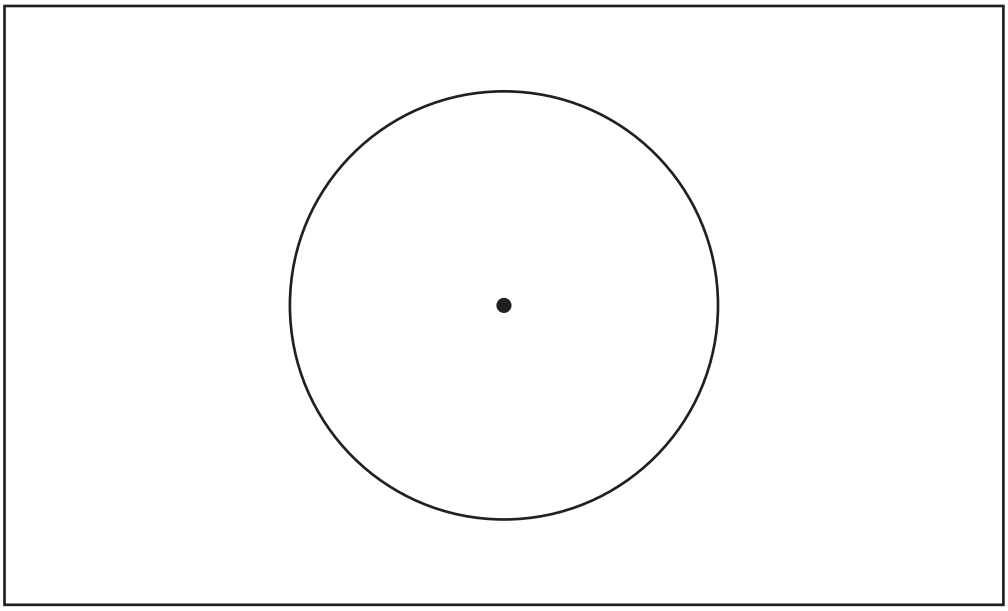

Fig. 6 for Question 2

© UCLES 2004

BLANK PAGE

BLANK PAGE

BLANK PAGE

University of Cambridge International Examinations is part of the University of Cambridge Local Examinations Syndicate (UCLES), which is itself a department of the University of Cambridge.