www.igexams.com

Centre Number	Candidate Number	Name

UNIVERSITY OF CAMBRIDGE INTERNATIONAL EXAMINATIONS
International General Certificate of Secondary Education

GEOGRAPHY **0460/04**

Paper 4 Alternative to Coursework

May/June 2005

1 hour 45 minutes

INSERT

READ THESE INSTRUCTIONS FIRST

This insert contains all the Figures referred to in the Questions.

Write your Centre number, candidate number and name in the spaces provided and attach it to your answer paper/answer booklet.

This document consists of **3** printed pages and **1** blank page.

SP (DR) S84251/2
© UCLES 2005

UNIVERSITY of CAMBRIDGE
International Examinations

[Turn over

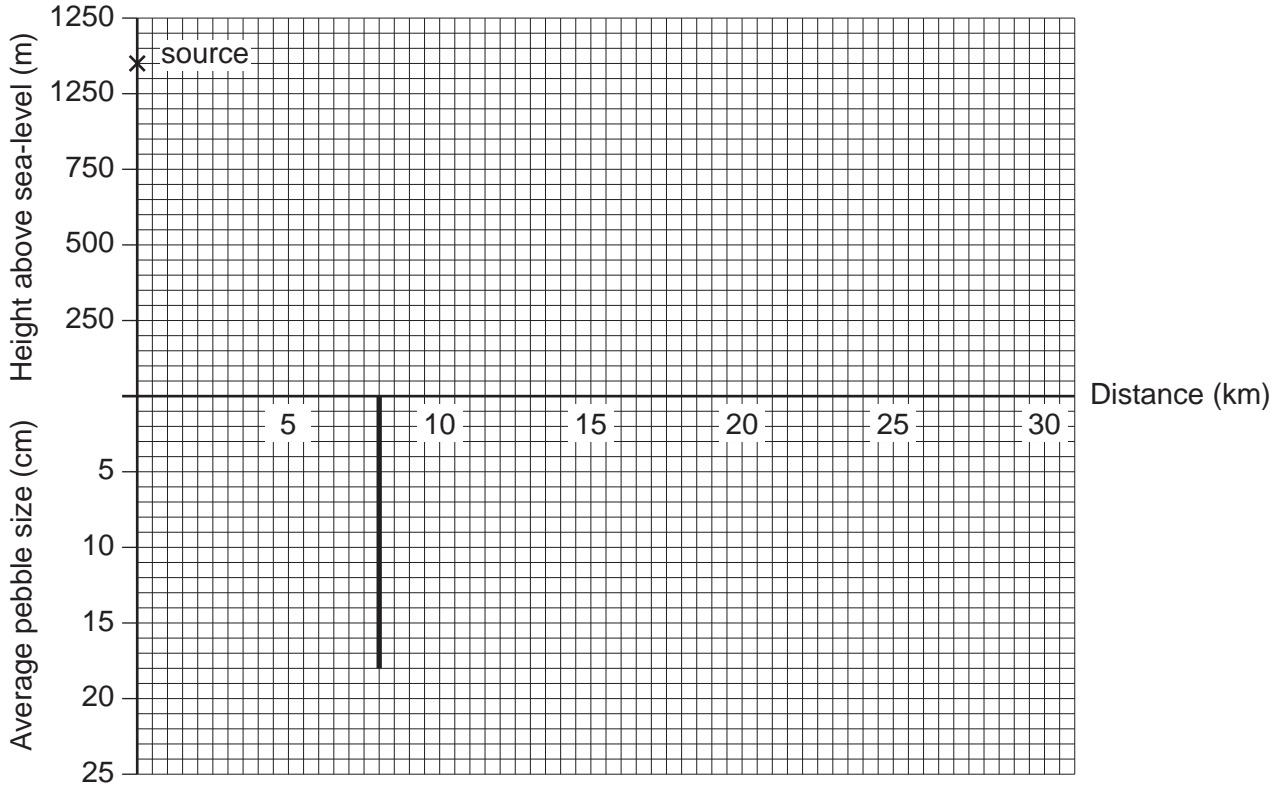

Fig. 1 for Question 1

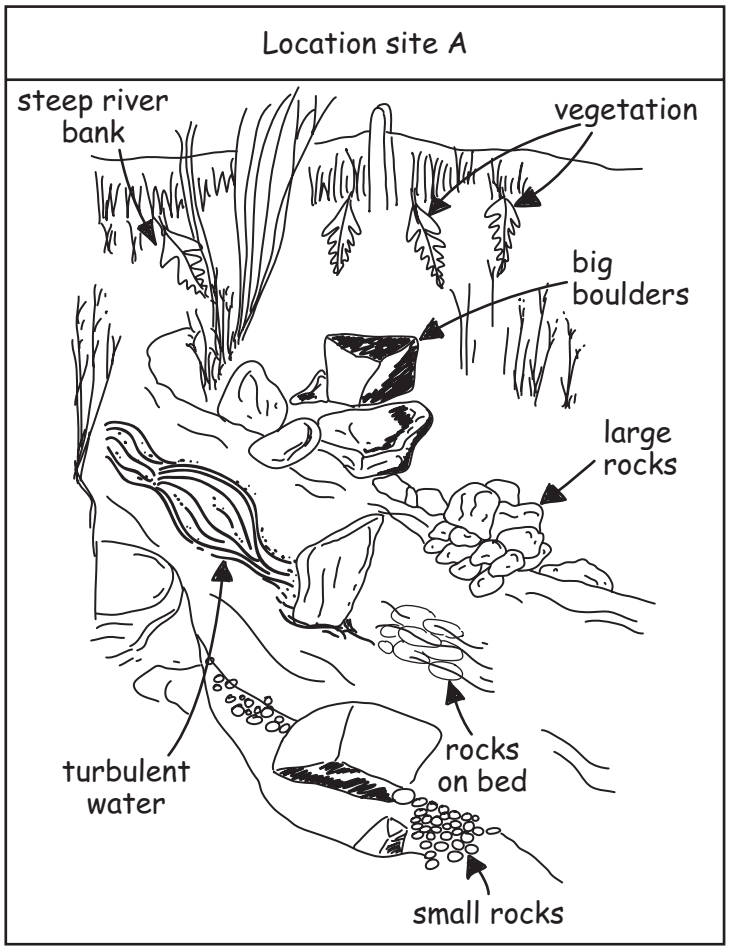

Fig. 2 for Question 1

© UCLES 2005

Total amount of traffic

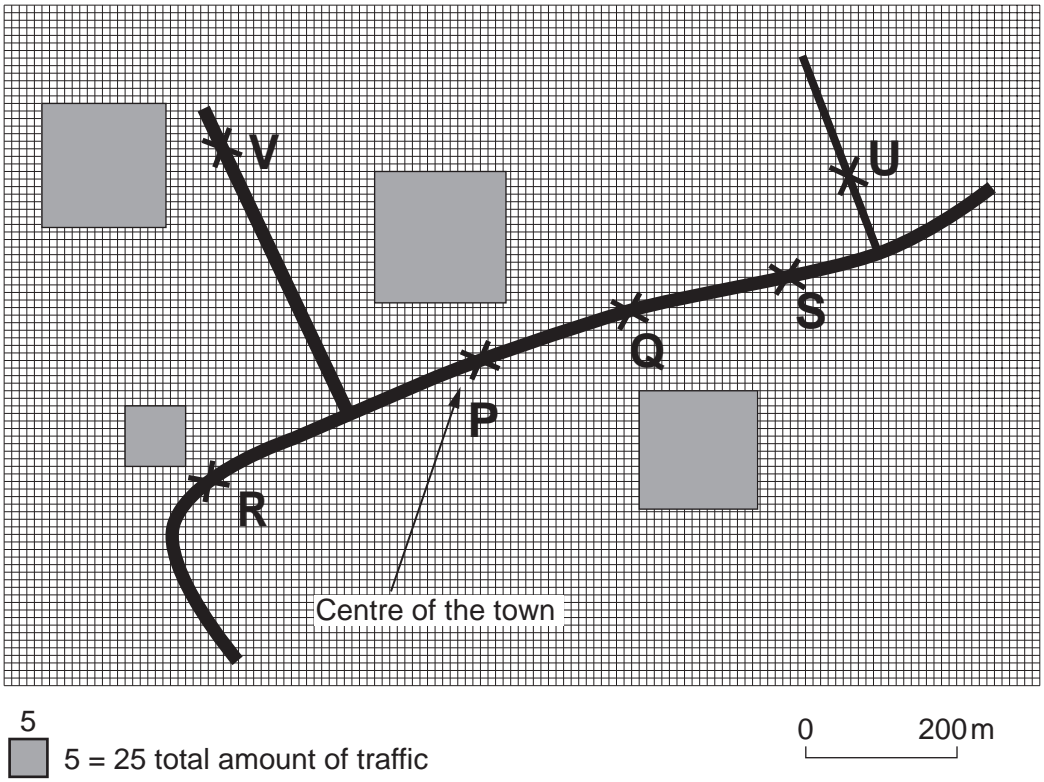

Fig. 3 for Question 2

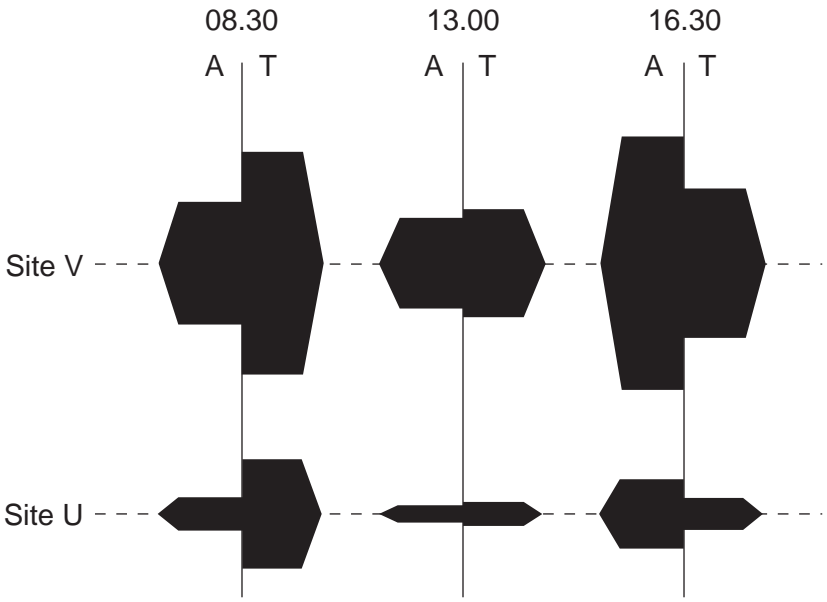

A = Away from town centre (Site P)

T = Towards town centre (Site P)

Fig. 4 for Question 2

© UCLES 2005

BLANK PAGE

University of Cambridge International Examinations is part of the University of Cambridge Local Examinations Syndicate (UCLES), which is itself a department of the University of Cambridge.

© UCLES 2005