UNIVERSITY OF CAMBRIDGE INTERNATIONAL EXAMINATIONS
International General Certificate of Secondary Education

GEOGRAPHY **0460/43**

Paper 4 Alternative to Coursework **May/June 2012**

INSERT

1 hour 30 minutes

READ THESE INSTRUCTIONS FIRST

This Insert contains Fig. 2 for Question 1 and Figs 5 and 6 for Question 2.

The Insert is **not** required by the Examiner.

This document consists of **3** printed pages and **1** blank page.

DC (SJF/CGW) 46961/6
© UCLES 2012

UNIVERSITY of CAMBRIDGE
International Examinations

www.theallpapers.com

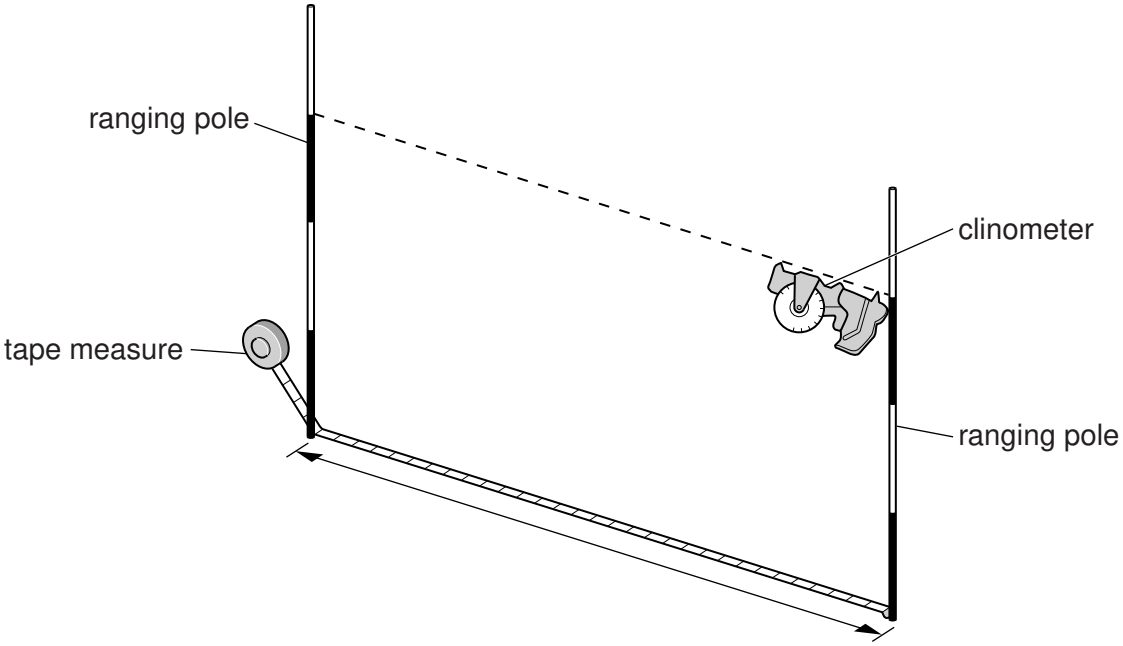

Fig. 2 for Question 1

Measuring equipment

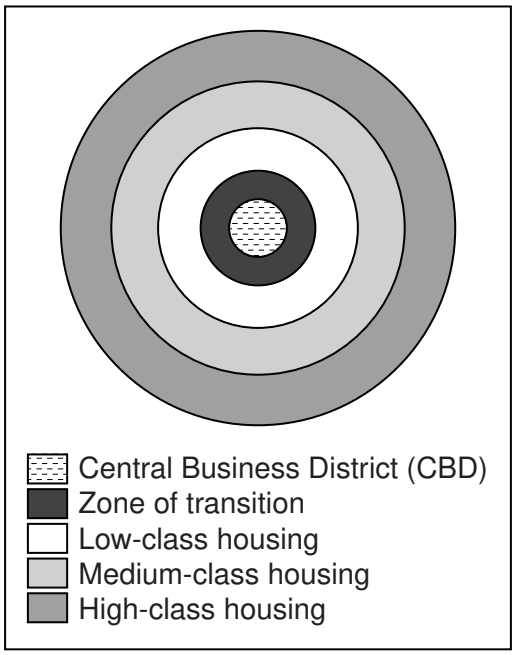

Fig. 5 for Question 2

Textbook model of land use

© UCLES 2012

www.theallpapers.com

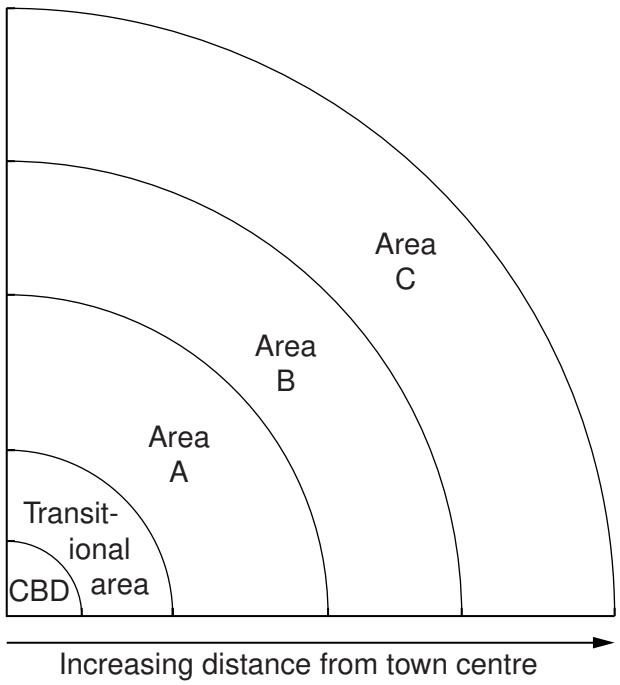

Fig. 6 for Question 2

Different housing areas used in the survey

Key

Area A: terraced houses built around 1900

Area B: semi-detached houses built in the 1930s

Area C: detached houses built since 2000

www.theallpapers.com

BLANK PAGE

Permission to reproduce items where third-party owned material protected by copyright is included has been sought and cleared where possible. Every reasonable effort has been made by the publisher (UCLES) to trace copyright holders, but if any items requiring clearance have unwittingly been included, the publisher will be pleased to make amends at the earliest possible opportunity.

University of Cambridge International Examinations is part of the Cambridge Assessment Group. Cambridge Assessment is the brand name of University of Cambridge Local Examinations Syndicate (UCLES), which is itself a department of the University of Cambridge.

© UCLES 2012

www.theallpapers.com